$82 \cdot 4$	$(41 + 41) \cdot 4$	$45 \cdot 6$
$144 \cdot 3$	$144 + 288$	$3 \cdot 45 \cdot 2$
$999 \cdot 2$	$1000 \cdot 2 - 2$	$310 - 126$
$4 \cdot (2 + 180)$	$364 \cdot 2$	$510 - 326$
$160 \cdot 7$	$320 + 160 \cdot 5$	$534 + 235$
$50 \cdot 5$	$2 \cdot 150 - 50$	$433 + 336$
$230 + 240$	$230 \cdot 2 + 10$	$317 + 240$

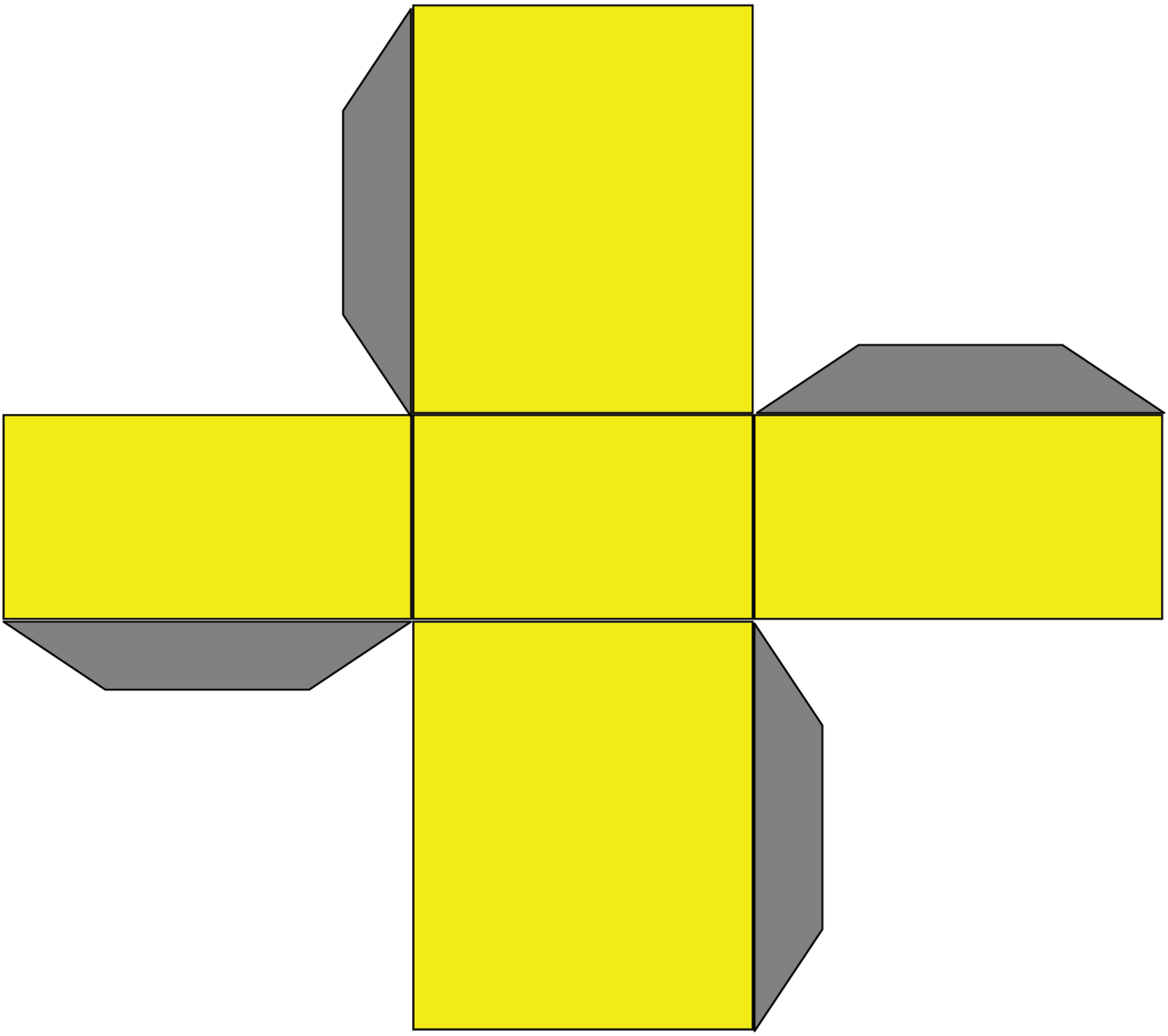

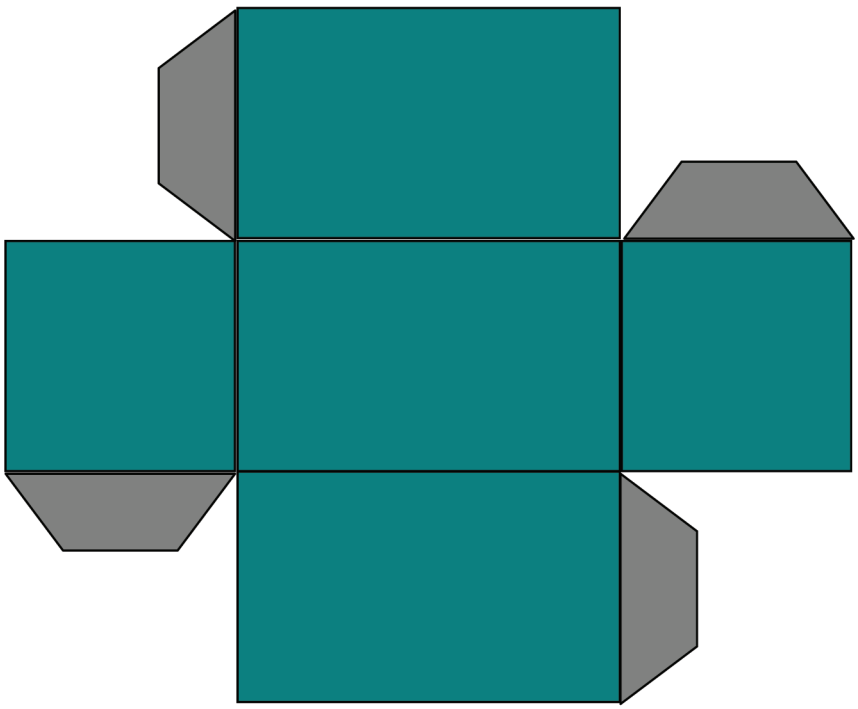

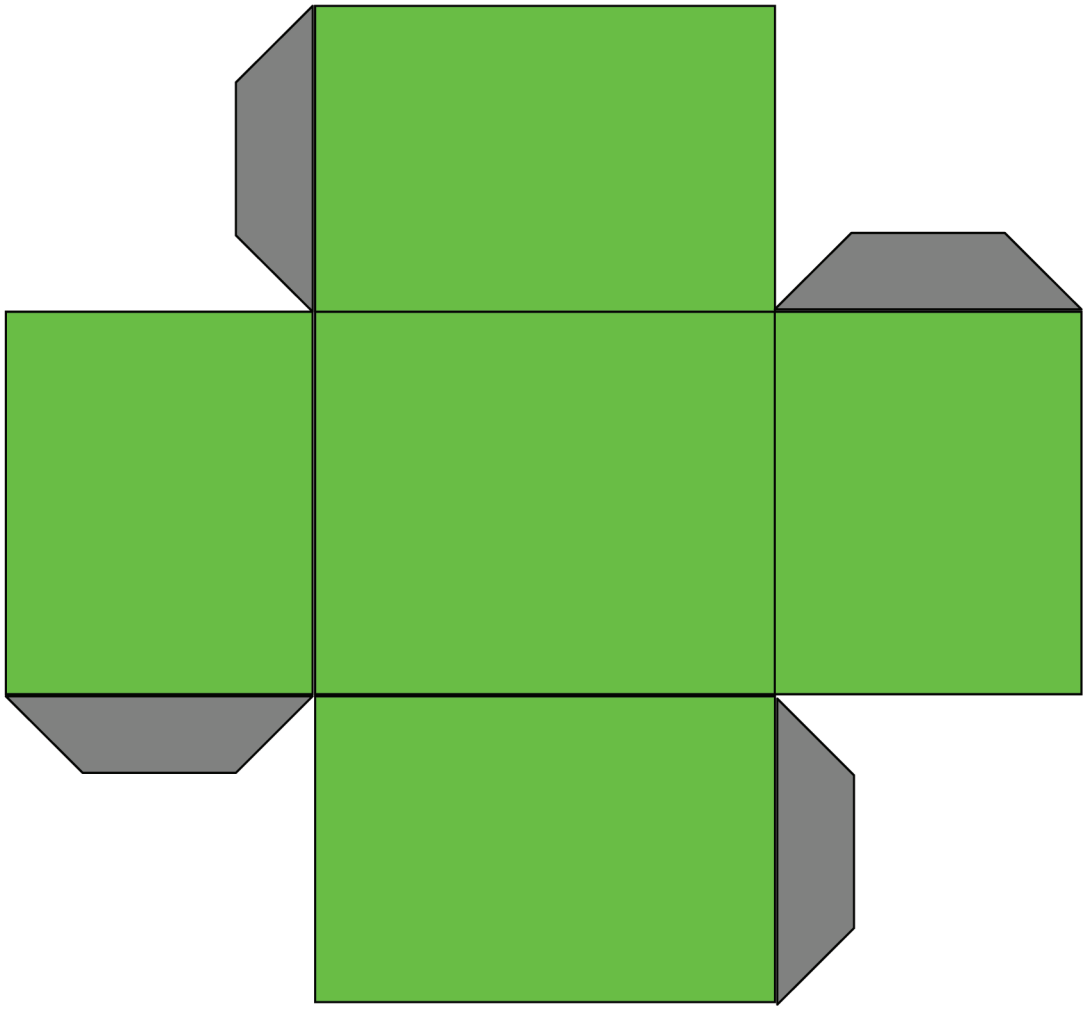

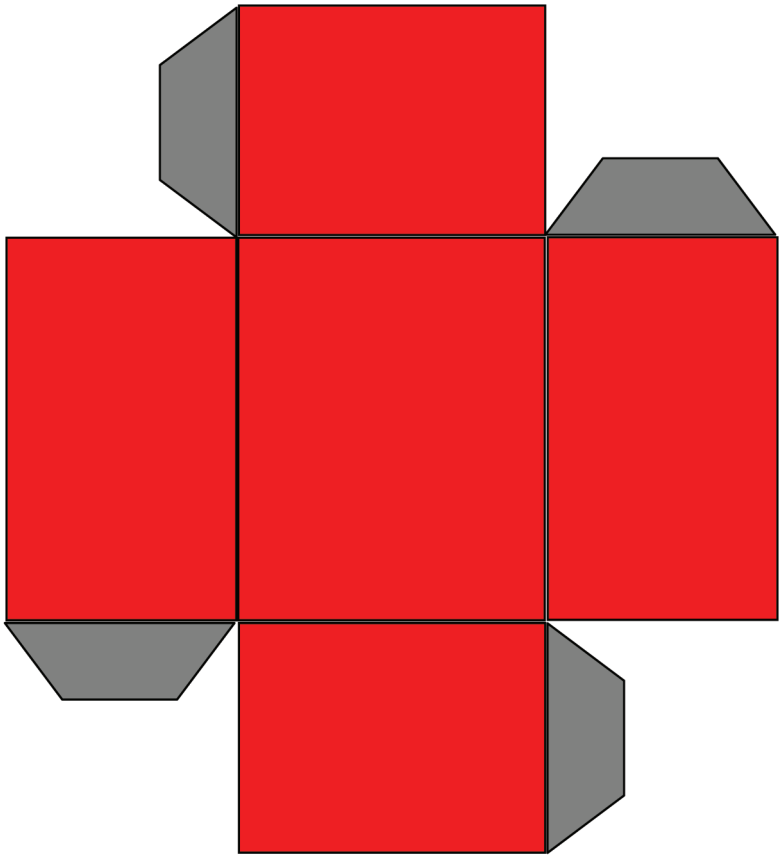

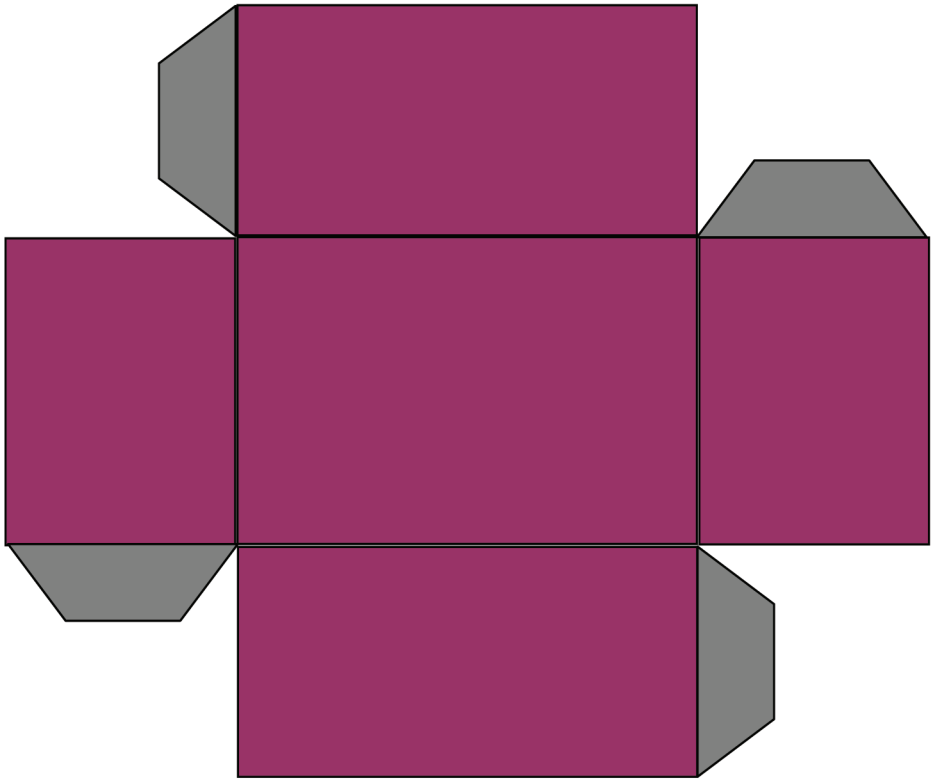

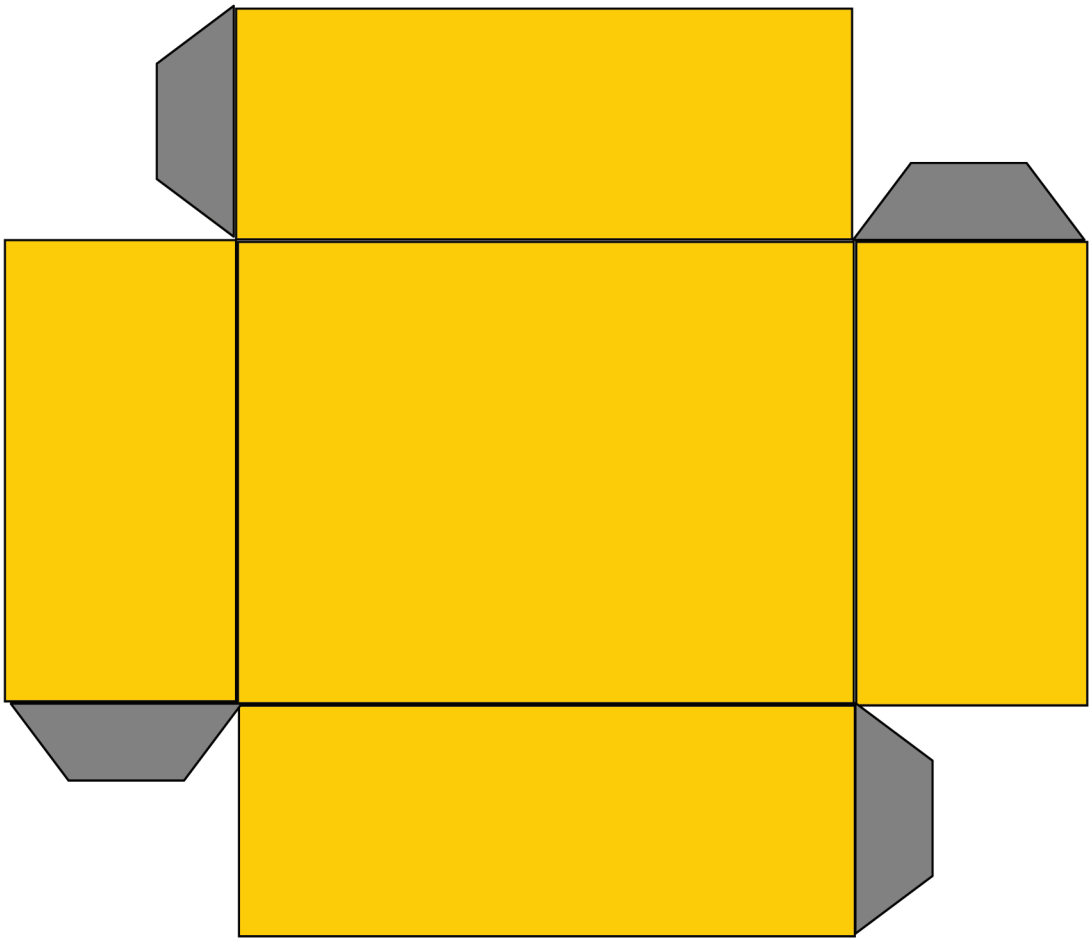

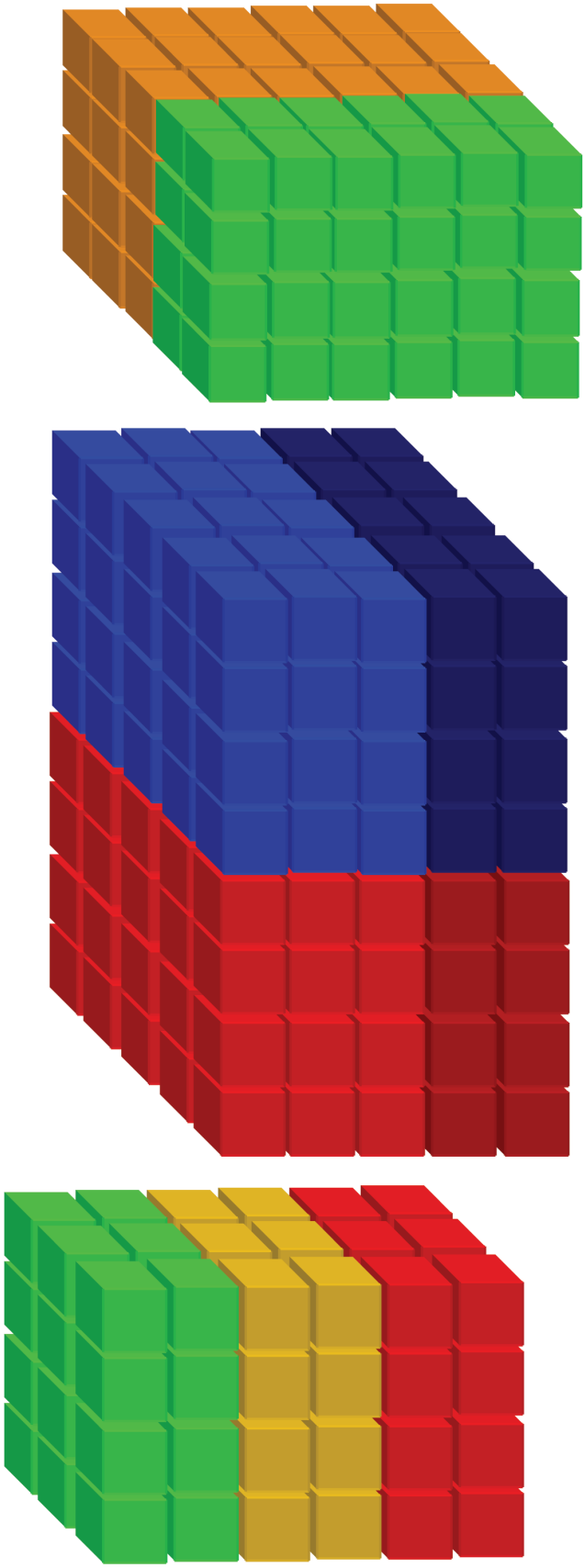

240

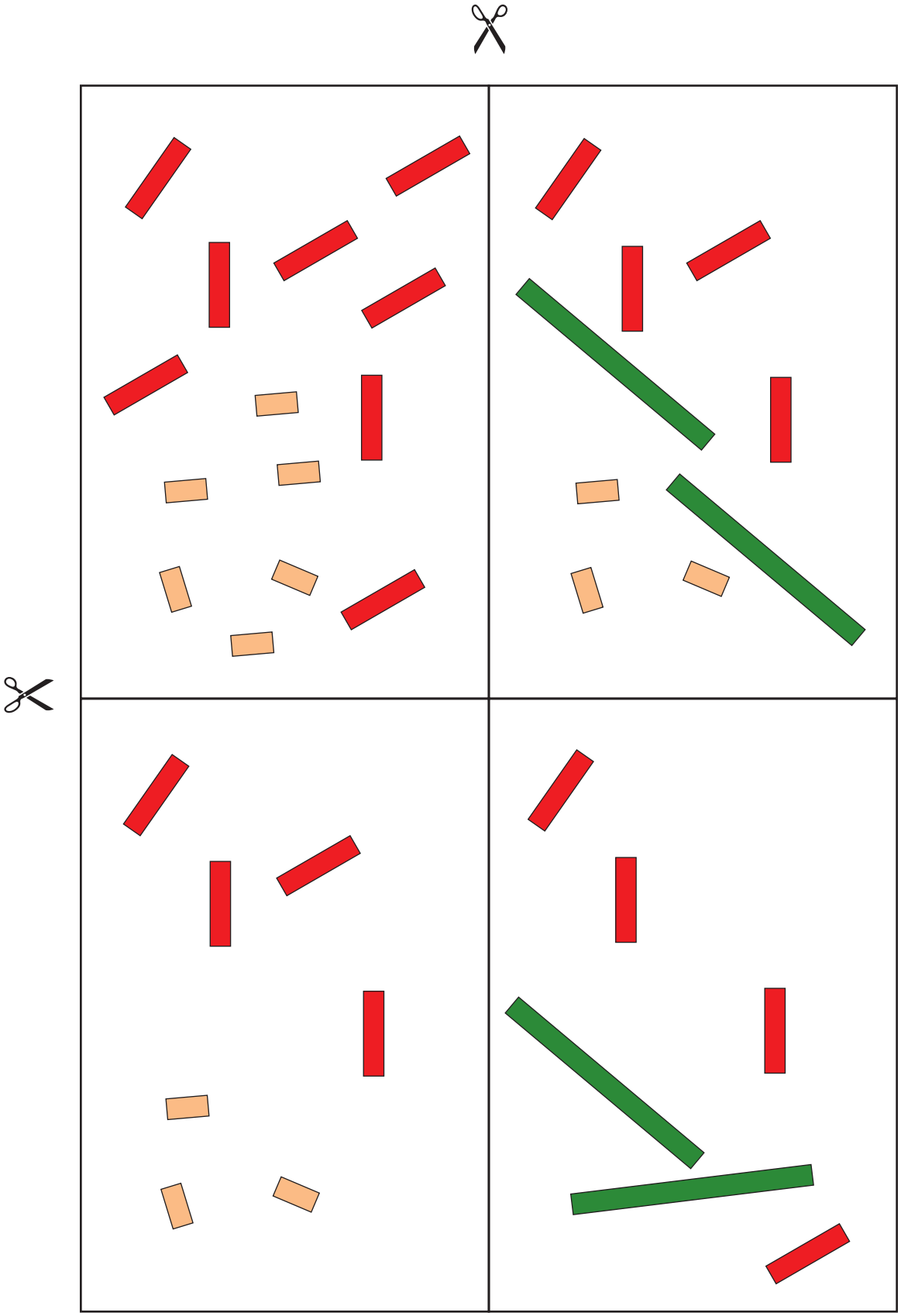

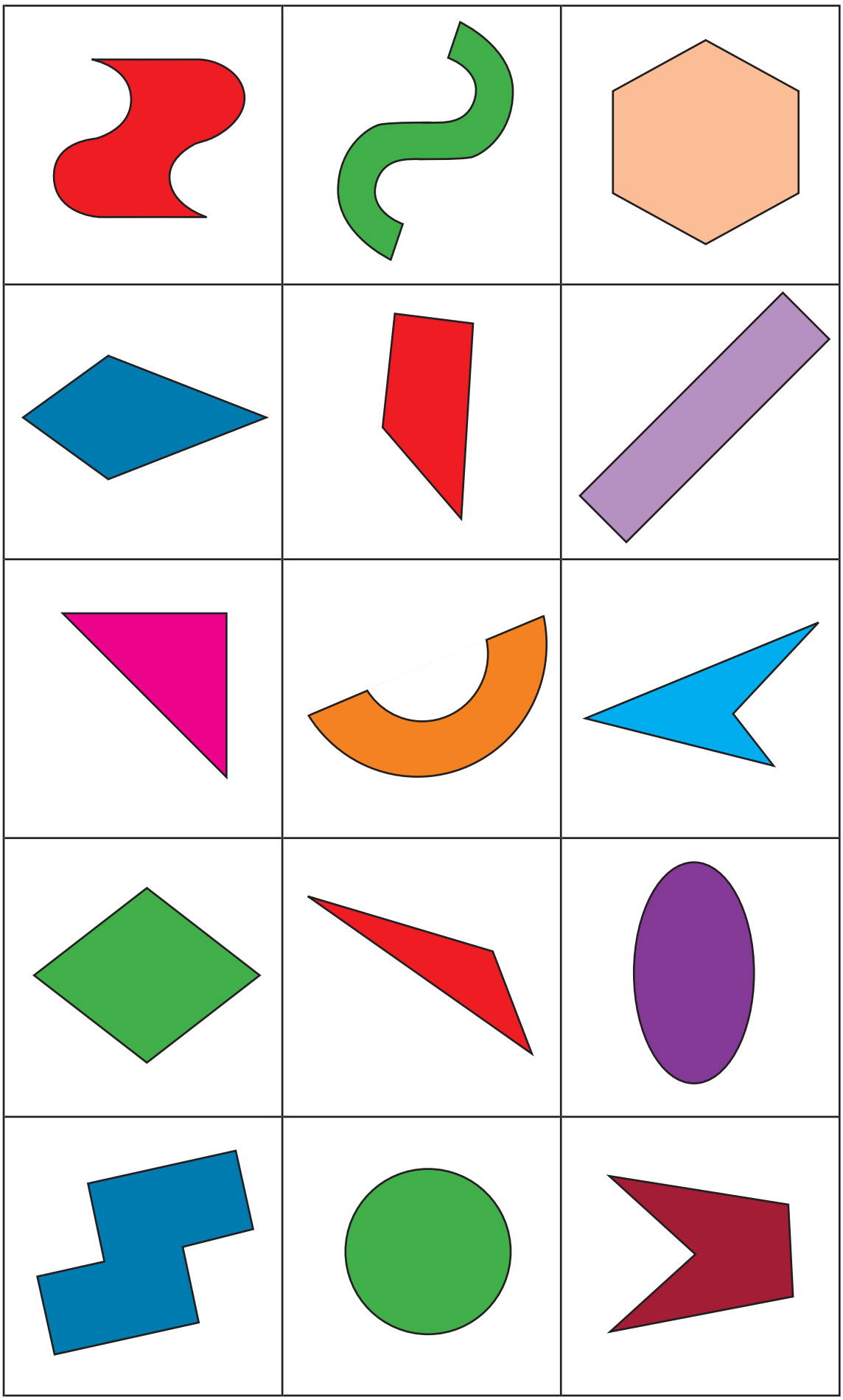

Katiék tegnap elmentek megnézni most épülő lakásukat. A lakás egy sorházban lesz.

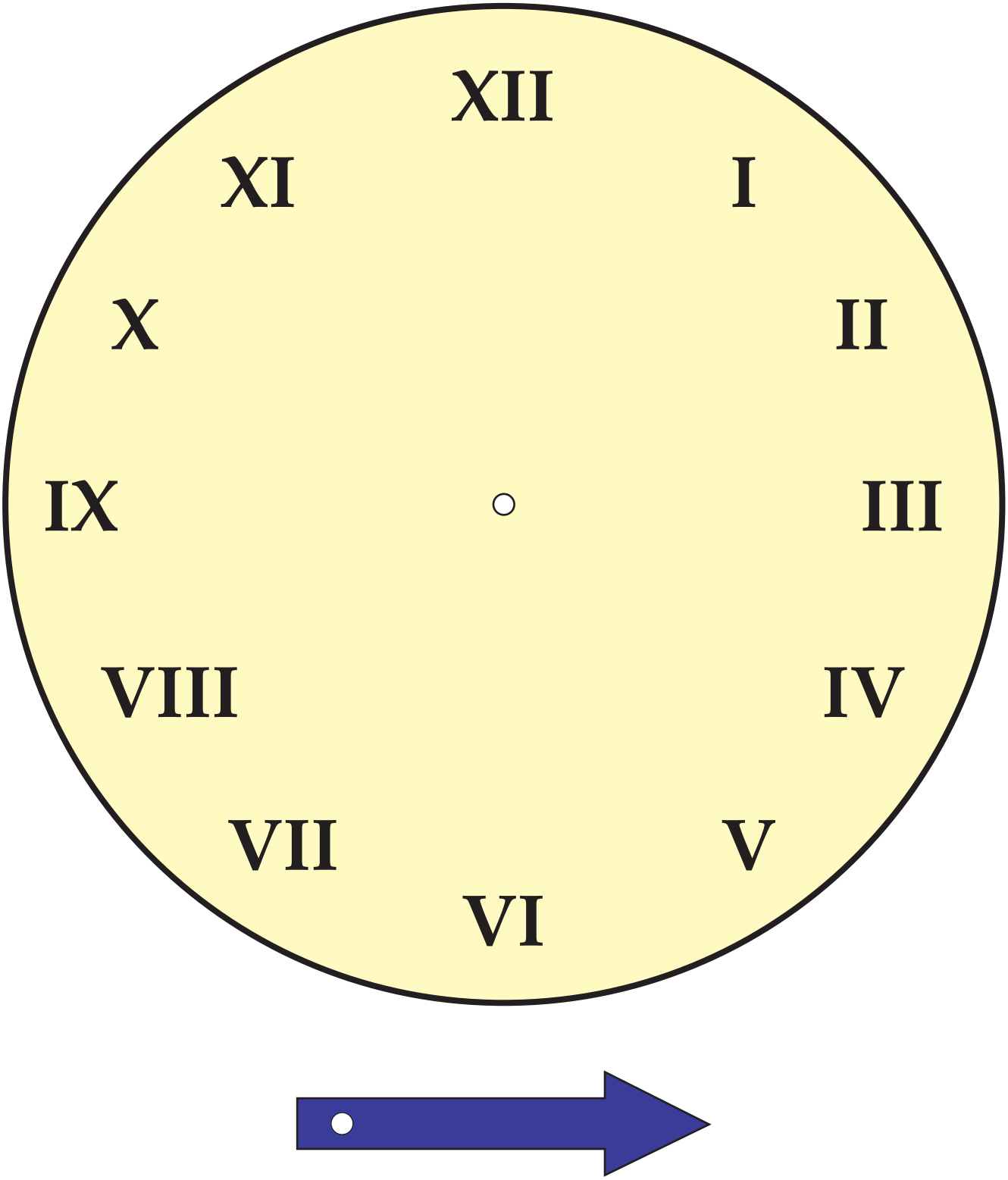

Ebben a házban hat egyforma lakást építenek. Amikor odaértek, éppen a burkolók kezdték meg a munkát. A konyhákat és a fürdőszobákat követték. Konyhánként 136 járólapot kell lerakni és 214 csempét felrakni a falra. A fürdőszobákban 72 járólap és 324 csempe lesz. Hány lapot kell összesen lerakniuk a burkolóknak?

XII
I
II
III
IV
V
VI
VII
VIII
IX
X
XI

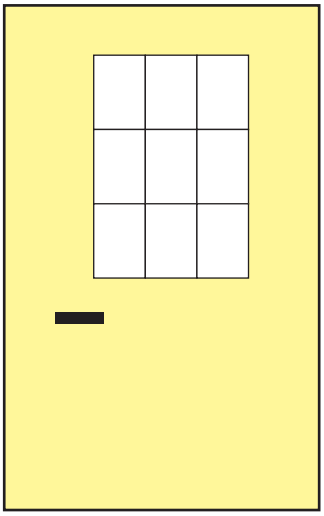

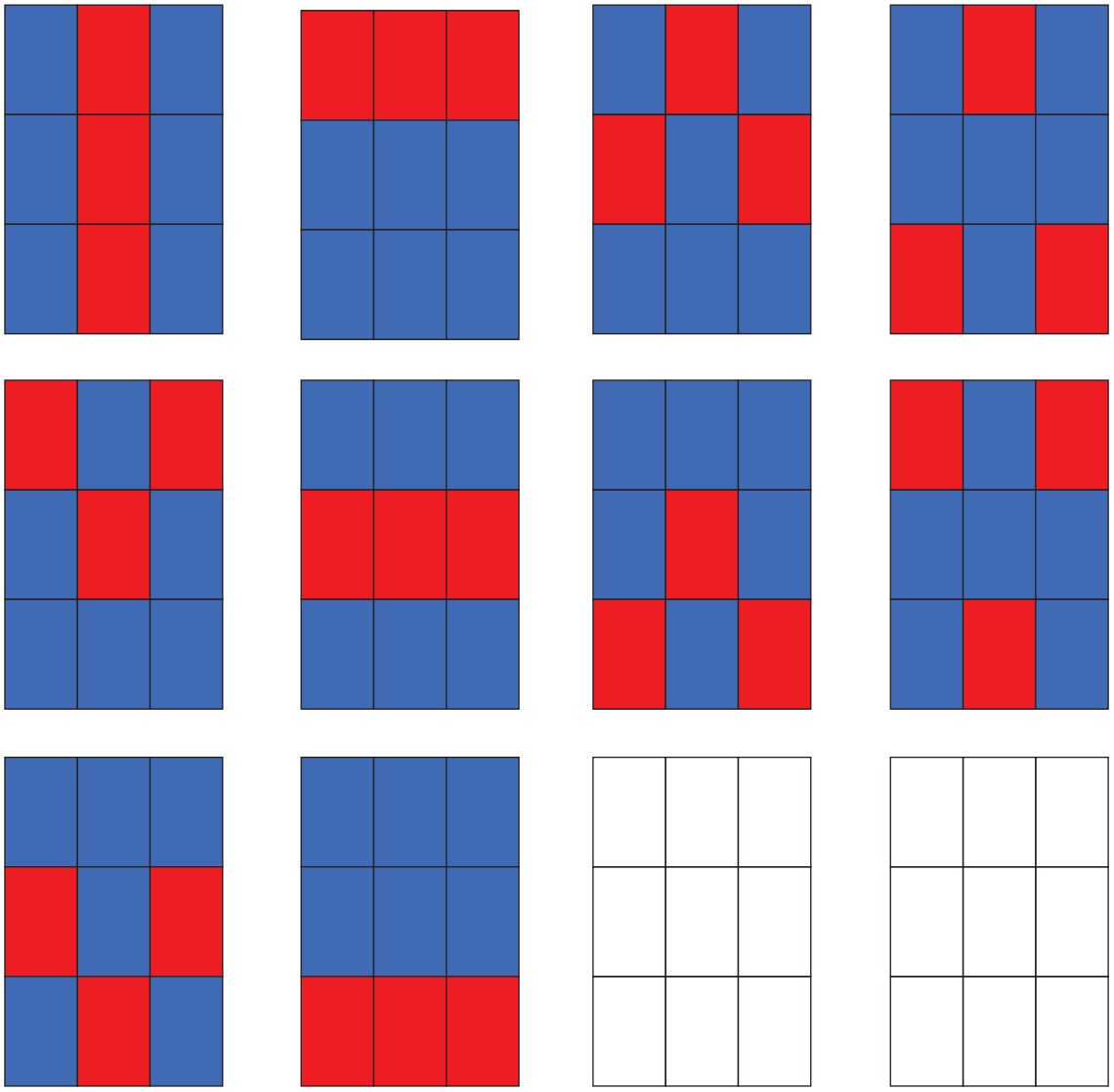

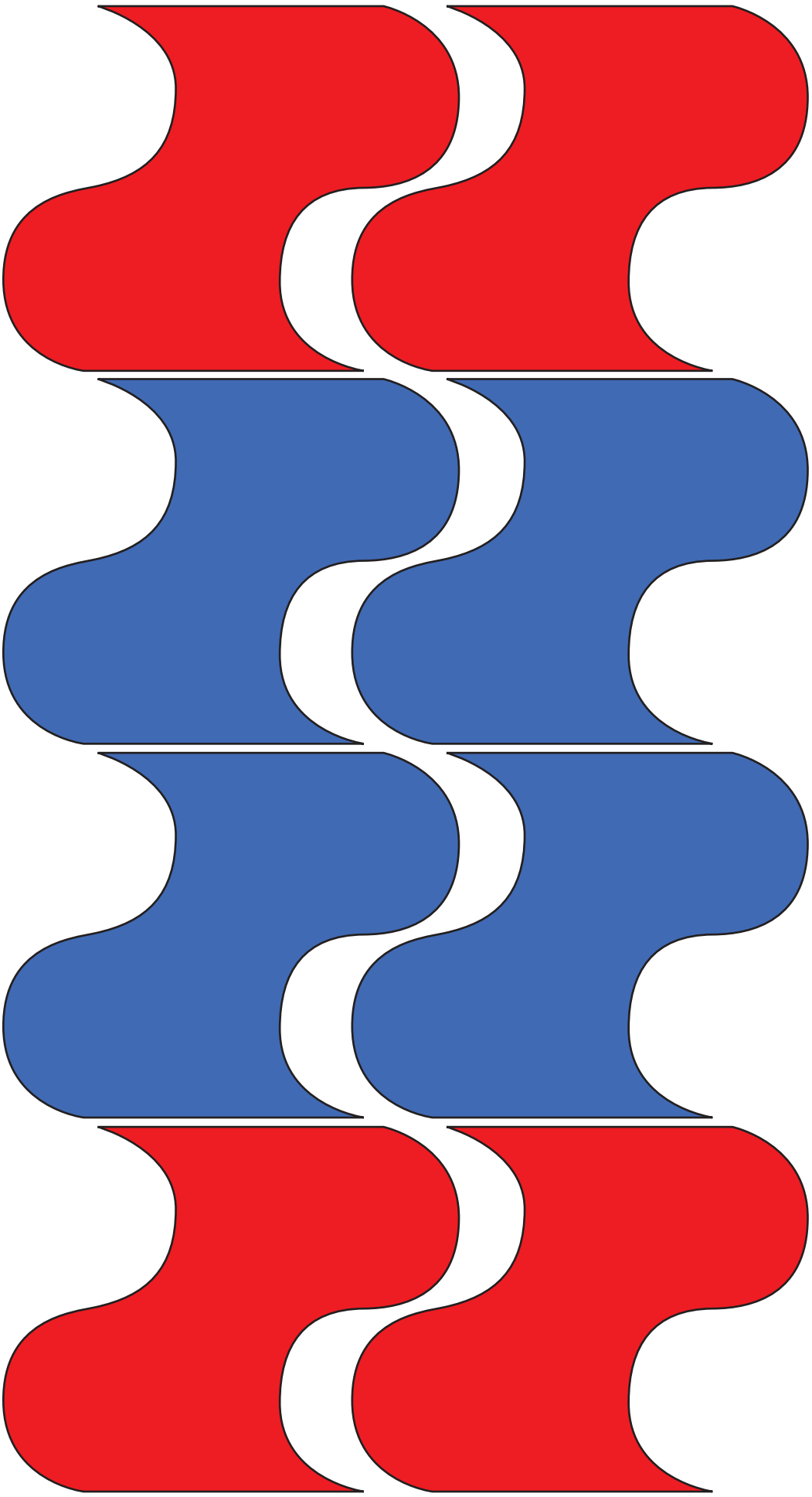

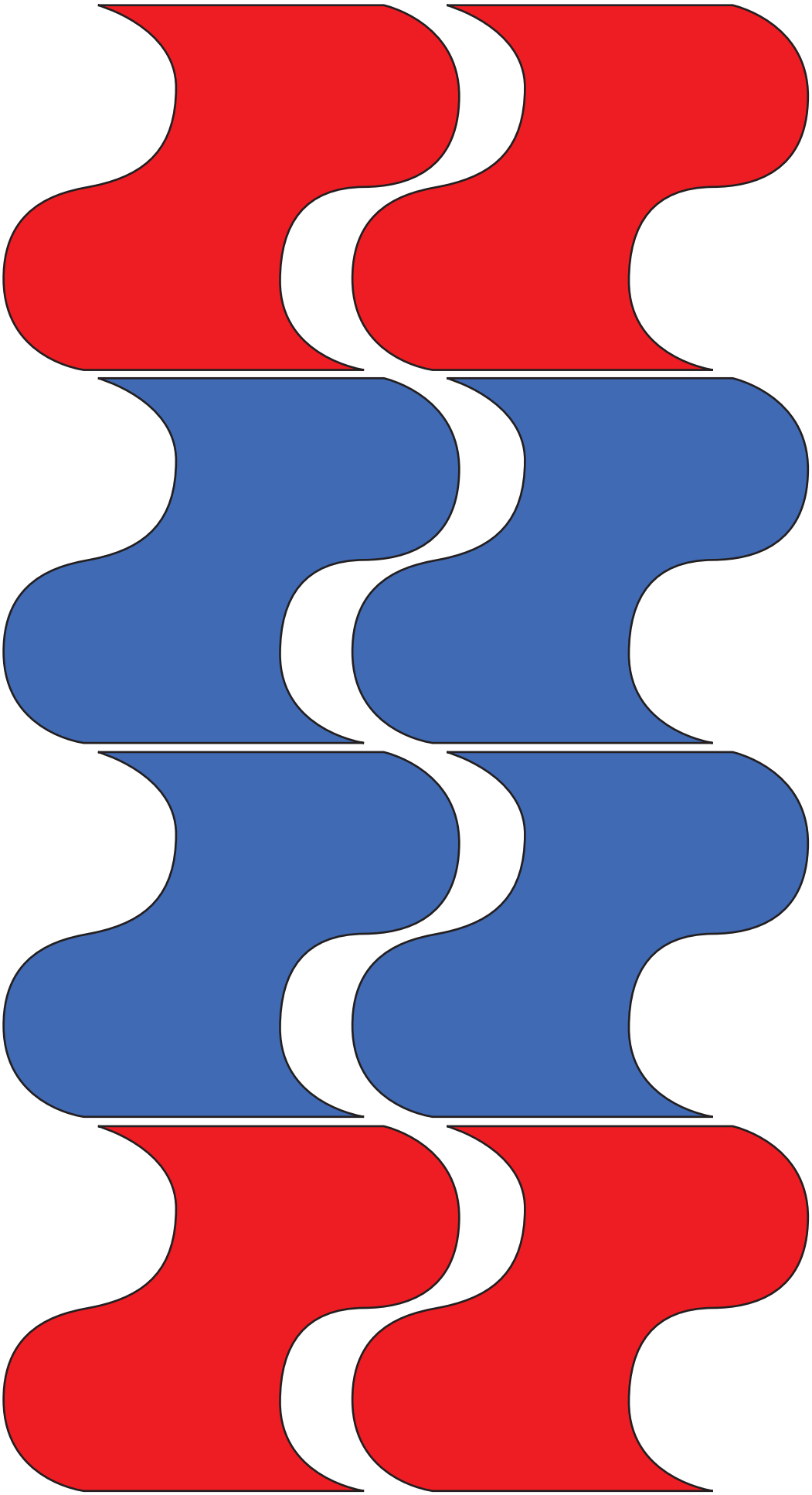

$5 \cdot 5 \cdot 5 \cdot 6 \cdot 2$	$54 \cdot 4 \cdot 4 \cdot 3$	$32 \cdot 6 \cdot 4$
$25 \cdot 10 \cdot 6$	$27 \cdot 4 \cdot 8 \cdot 3$	$32 \cdot 3 \cdot 8$
$12 \cdot 5 \cdot 5 \cdot 5$	$54 \cdot 6 \cdot 8$	$16 \cdot 6 \cdot 8$
$50 \cdot 3 \cdot 5 \cdot 2$	$54 \cdot 8 \cdot 3 \cdot 2$	$32 \cdot 2 \cdot 3 \cdot 4$
$50 \cdot 6 \cdot 5$	$9 \cdot 6 \cdot 8 \cdot 6$	$24 \cdot 8 \cdot 4$
$100 \cdot 5 \cdot 3$	$108 \cdot 8 \cdot 3$	$24 \cdot 2 \cdot 4 \cdot 4$
$125 \cdot 4 \cdot 3$	$108 \cdot 4 \cdot 6$	$48 \cdot 2 \cdot 8$
$125 \cdot 2 \cdot 6$	$48 \cdot 9 \cdot 6$	$48 \cdot 4 \cdot 4$
$25 \cdot 2 \cdot 5 \cdot 6$	$24 \cdot 9 \cdot 3 \cdot 4$	$96 \cdot 8$
$30 \cdot 10 \cdot 5$	$216 \cdot 2 \cdot 6$	$12 \cdot 8 \cdot 8$

	2		1	·	7							2	·	3
1		7								9	6			
	6		7	·	2					6	0	8	·	
		5										6		

$18 \cdot 4 \cdot 6$	$12 \cdot 20$	$18 \cdot 24$	$120 + 120$	$16 \cdot 4 \cdot 10$
$12 \cdot 16$	$36 \cdot 12$	$48 \cdot 16$	$50 \cdot 16$	$48 \cdot 20$
$50 \cdot 20$	$18 \cdot 12$	$24 \cdot 10$	$16 \cdot 6 \cdot 8$	$72 \cdot 6$
$36 \cdot 10$	$24 \cdot 4 \cdot 2$	$360 + 72$	$36 \cdot 6$	$240 - 24$

14. melléklet

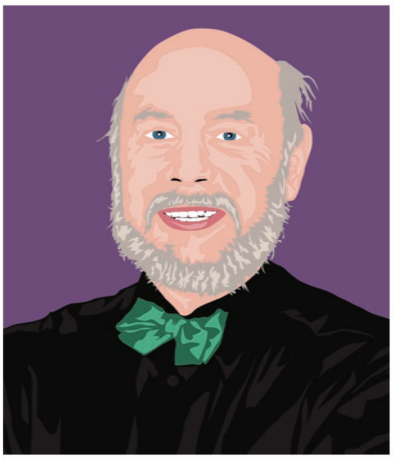

Ha ilyen lenne a NAGYPAPA,

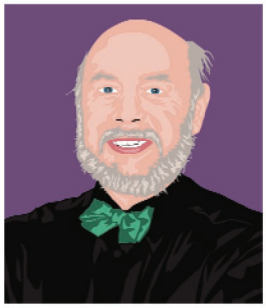

akkor ilyen lenne a FIA,

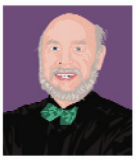

és ilyen az UNOKÁJA.

15. melléklet

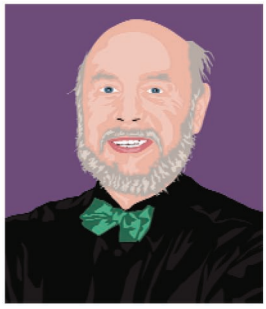

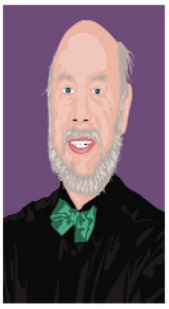

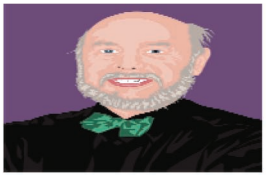

16. melléklet

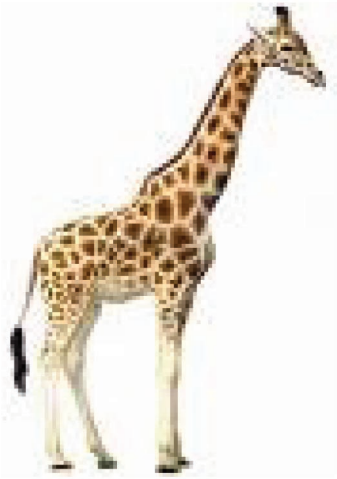

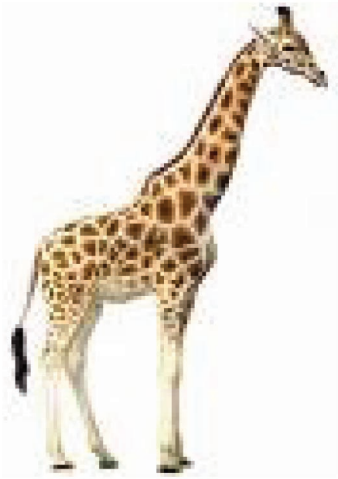

17. melléklet

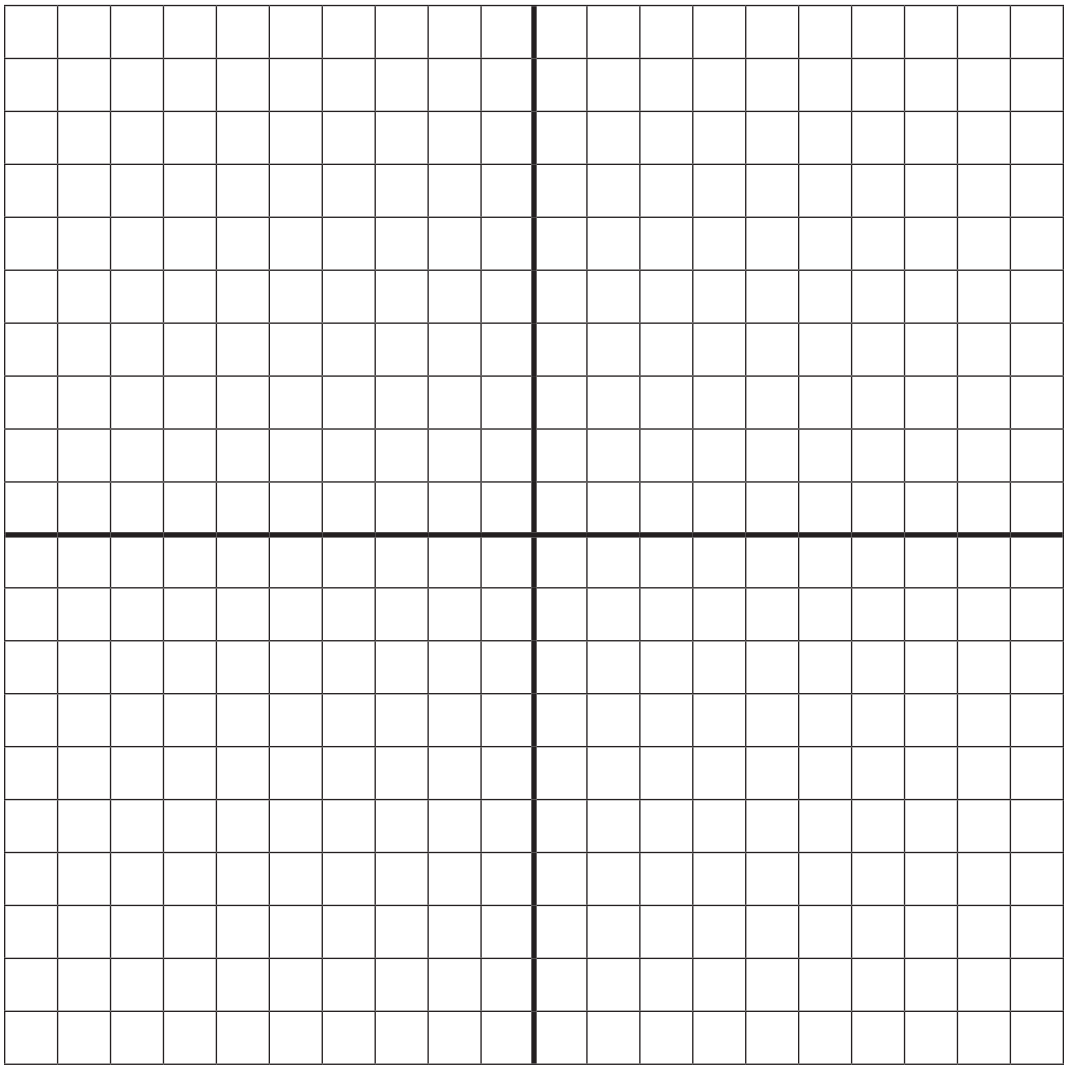

Név: .....

1.

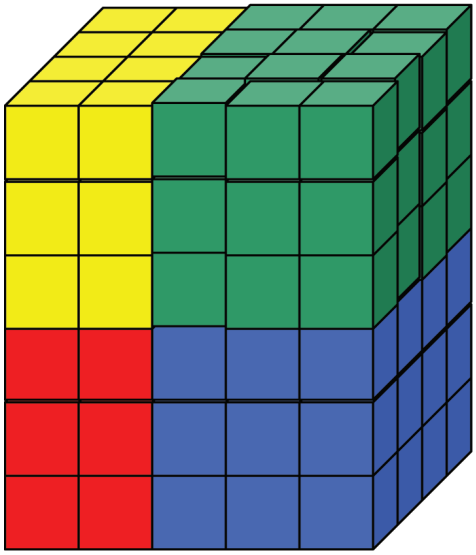

Hány kockából áll a téglatest? Olvasd le többféleképpen!

2.

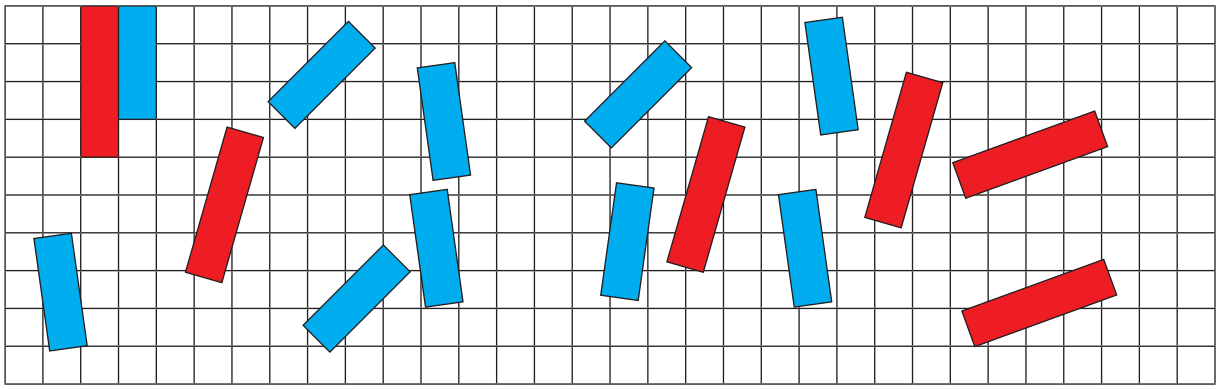

Hány egység a négyzethálós lap területe? Legyen az egység egy kis négyzet területe!

Mekkora a színes lapokkal lefedett terület?

Mekkora terület maradt lefedetlenül?

3. Ezekből a számokból állíts össze szorzatokat! Szorozd a háromjegyű számokat az egyjegyűekkel!

564	**436**	**7**	**9**	**3**

Kösd össze azokat a szorzatokat, amelyek összege kerek ezres!

4.

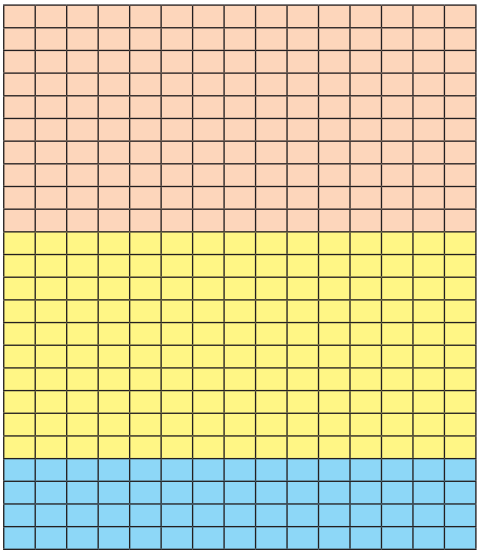

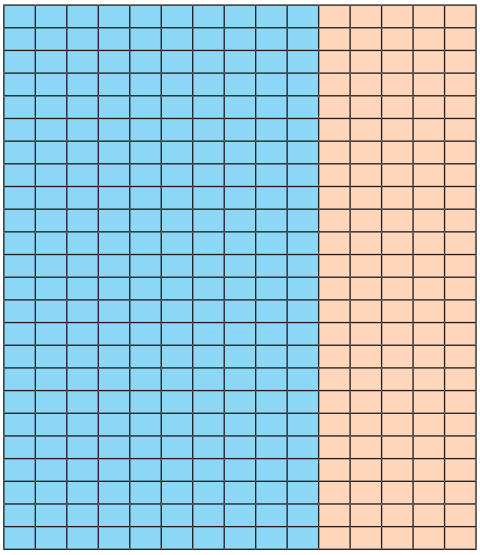

Olvass a rajzokról a színek szerint, és úgy számold ki a téglalapok területét!

5. Írd be a hiányzó számjegyeket, hogy jó legyen a szorzás!

	8	2	7	·							3	1	3	·													
4	9	6								1		6	5														

Név: .....

1.

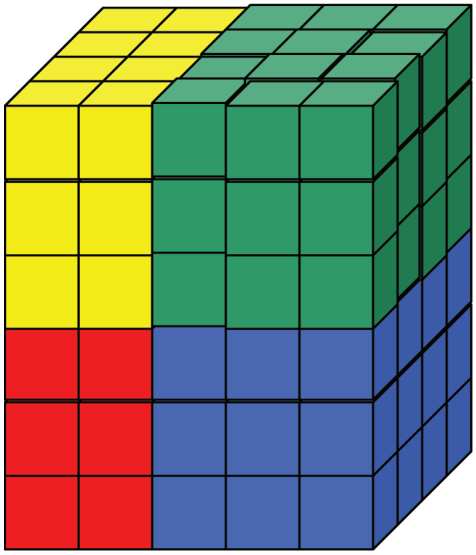

Hány kockából áll a téglatest? Olvasd le többféleképpen!

(3 · 4 + 2 · 4) · 3 · 2 = 120

5 · 6 · 4 = 120

(2 · 6 + 3 · 6) · 4 = 120

5 · 3 · 2 · 4 = 120

3 · 6 · 4 + 2 · 6 · 4 = 120

2.

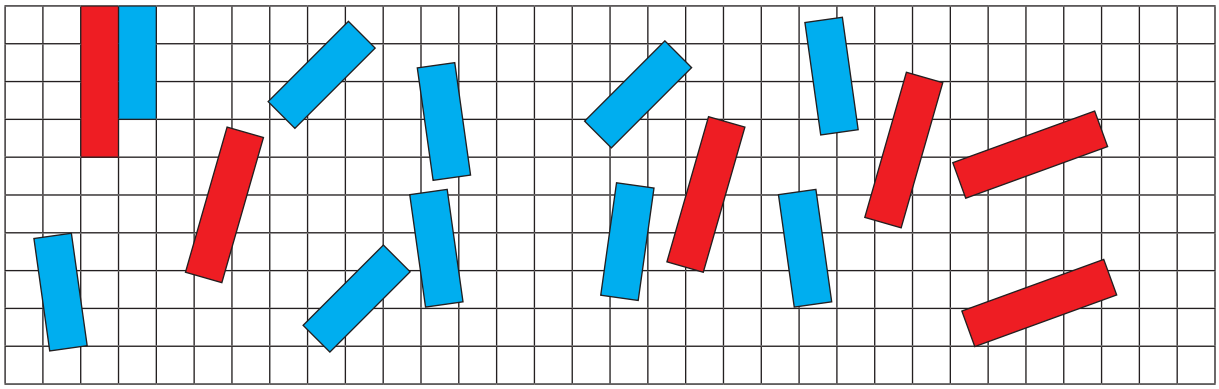

Hány egység a négyzethálós lap területe? Legyen az egység egy kis négyzet területe!

32 · 10 = 320

Mekkora a színes lapokkal lefedett terület?

4 · 6 + 3 · 10 = 54

Mekkora terület maradt lefedetlenül?

320 – 54 = 266

3. Ezekből a számokból állíts össze szorzatokat! Szorozd a háromjegyű számokat az egyjegyűekkel!

564	**436**	**7**	**9**	**3**

	5	6	4	·	7			5	6	4	·	9			4	3	6	·	3							
3	9	4	8				5	0	7	6				1	3	0	8									
	5	6	4	·	3			4	3	6	·	7			4	3	6	·	9							
1	6	9	2				3	0	5	2				3	9	2	4									

Kösd össze azokat a szorzatokat, amelyek összege kerek ezres!

4.

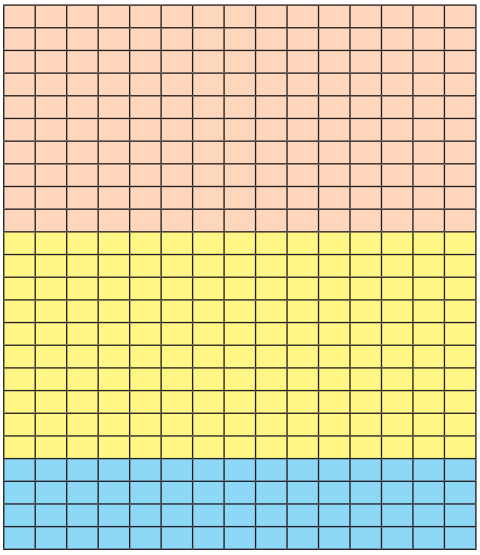

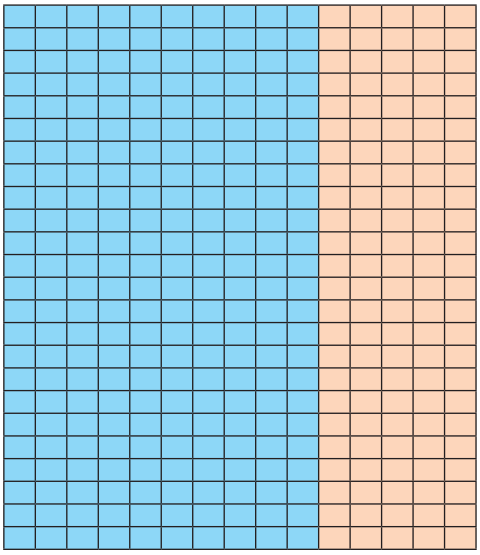

Olvass a rajzokról a színek szerint, és úgy számold ki a téglalapok területét!

1	5	·	2	4	=	1	5	·	1	0	·	2	+	1	5	·	4	=	3	6	0					
1	5	·	2	4	=	2	4	·	1	0	+	2	4	·	5	=	3	6	0							

5. Írd be a hiányzó számjegyeket, hogy jó legyen a szorzás!

	8	2	7	·	6						3	1	3	·	5											
4	9	6	2							1	5	6	5													